The 5 times-table

1 **a)** Match the pictures to the times-table facts.

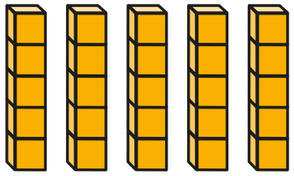

3 × 5

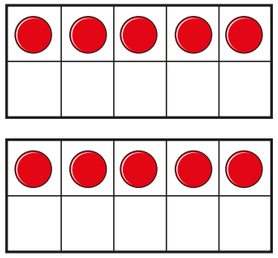

2 × 5

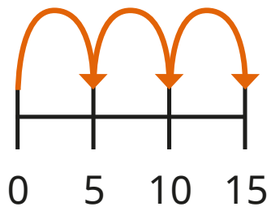

1 × 5

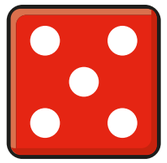

5 × 5

b) Draw a picture to show 4 × 5

2

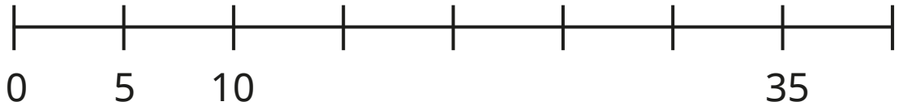

a) Complete the number line.

b) Which times-table does the number line show?

Tick your answer.

1 times-table

2 times-table

5 times-table

How do you know?

© White Rose Maths 2022

3 Complete the number sentences.

a) 5 × 5 = ☐

b) ☐ = 9 × 5

c) 5 × 6 = ☐

d) 5 × ☐ = 40

e) 35 = ☐ × 5

f) ☐ = 11 × 5

g) 5 × ☐ = 5

h) 5 × 0 = ☐

i) 10 = 5 × ☐

j) ☐ × 5 = 60

4

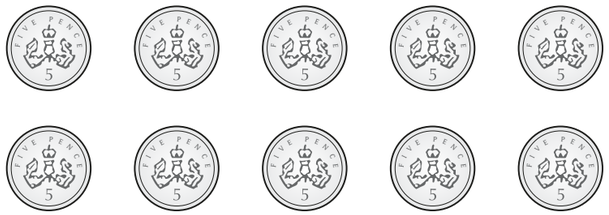

How much money does Ron have?

Complete the multiplication.

☐ × ☐ = ☐

Ron has ☐ p.

5 Write <, > or = to compare the calculations.

7 × 5 ◯ 5 × 8

6 × 5 ◯ 4 × 5 + 2 × 5

2 × 5 ◯ 3 × 5 – 1 × 5

12 × 2 ◯ 2 × 12

6

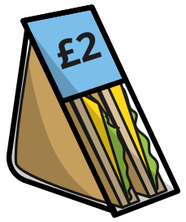

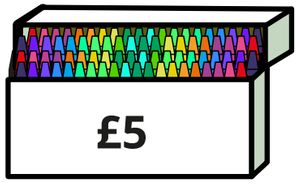

A sandwich costs £2 and a box of crayons costs £5

Jack buys 5 sandwiches and 3 boxes of crayons.

How much does he spend in total?

Jack spends £ ☐ in total.

© White Rose Maths 2022